Identify the organs.

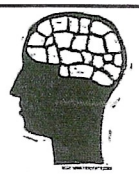	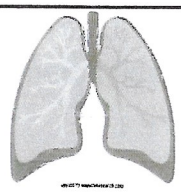	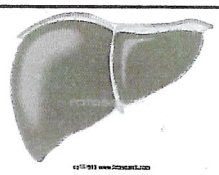
A Brain	B lungs	C liver
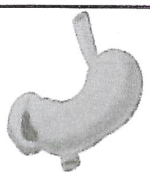	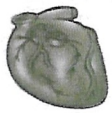	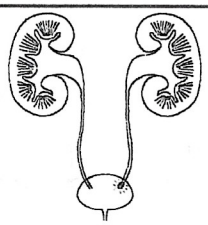
D stomach	E heart	F kidneys

Identify the parts of the musculoskeletal system.

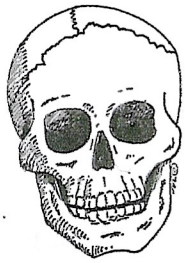	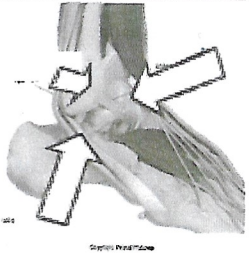	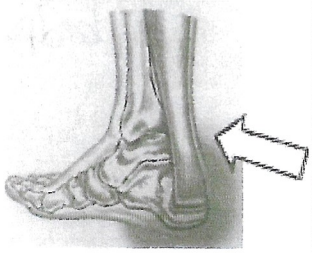
A skull	B ligament	C tendon
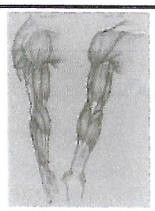	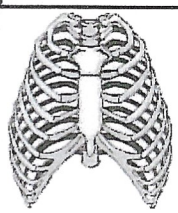	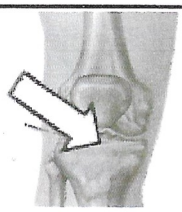
D muscle	E ribcage/ribs	F cartilage/kneecap